Classification of Living Things

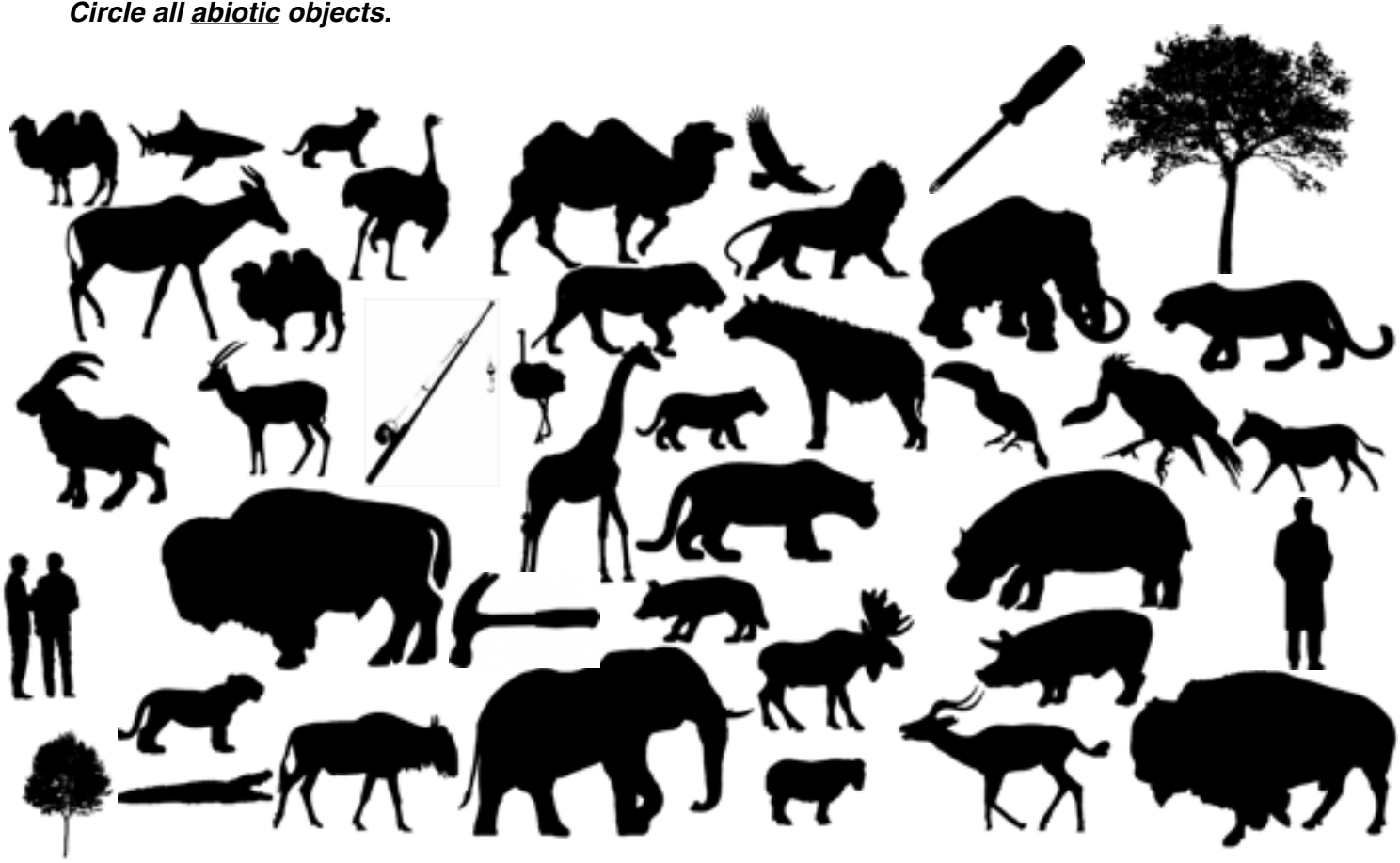

Circle all <u>abiotic</u> objects.

Please fill in the missing names.

1. Kingdom
2. Phylum
3. Class
4. _____
5. Family
6. Genus
7. _____

BIOMES

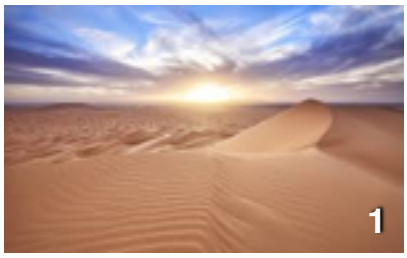

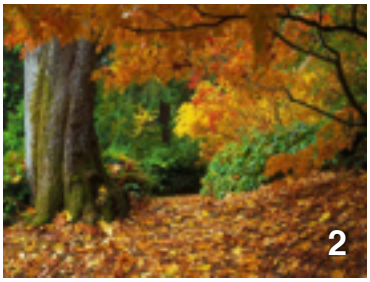

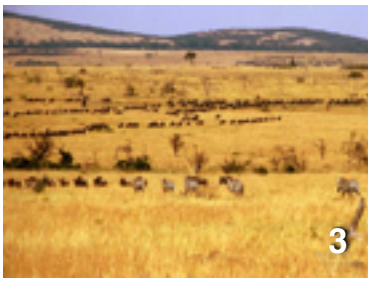

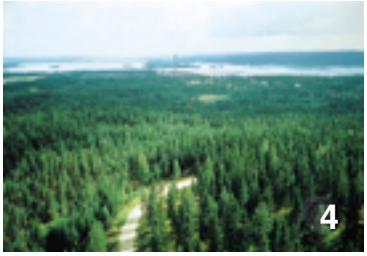

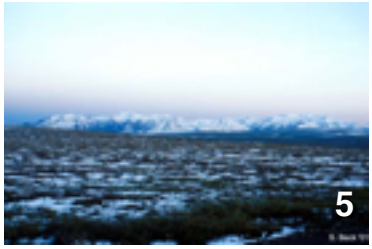

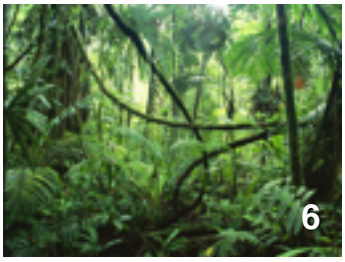

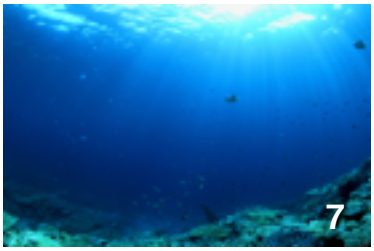

Word Bank

Tundra **Temperate Forest** **Desert** **Grassland** **Taiga** **Rainforest** **Aquatic**

Write the name of the biome above.

1 _____

2 _____

3 _____

4 _____

5 _____

6 _____

7 _____

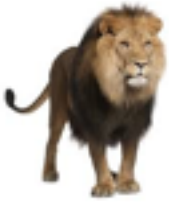

Draw a line to the matching biome.

Deciduous Trees

Largest Biome

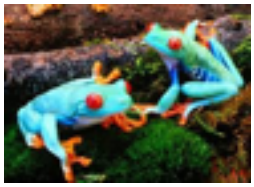

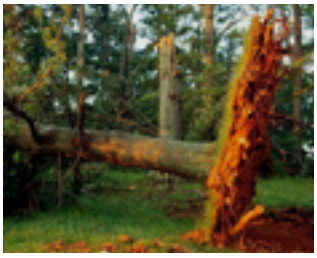

Permafrost

Nocturnal

Bones

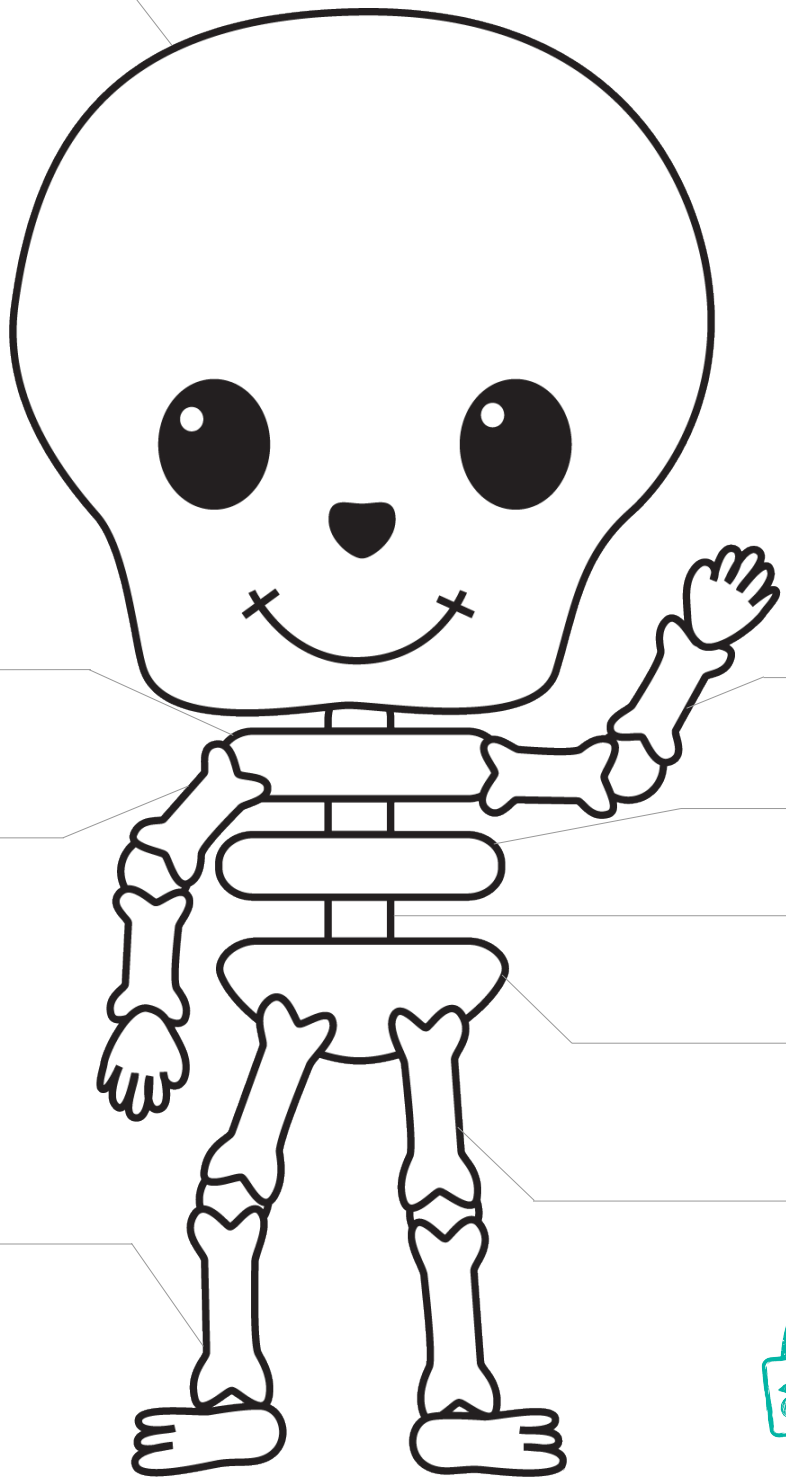

clavicle
cranium
femur
humerus
pelvis
ribs
tibia
ulna
vertebrae

kids activities Blog

The Muscular System

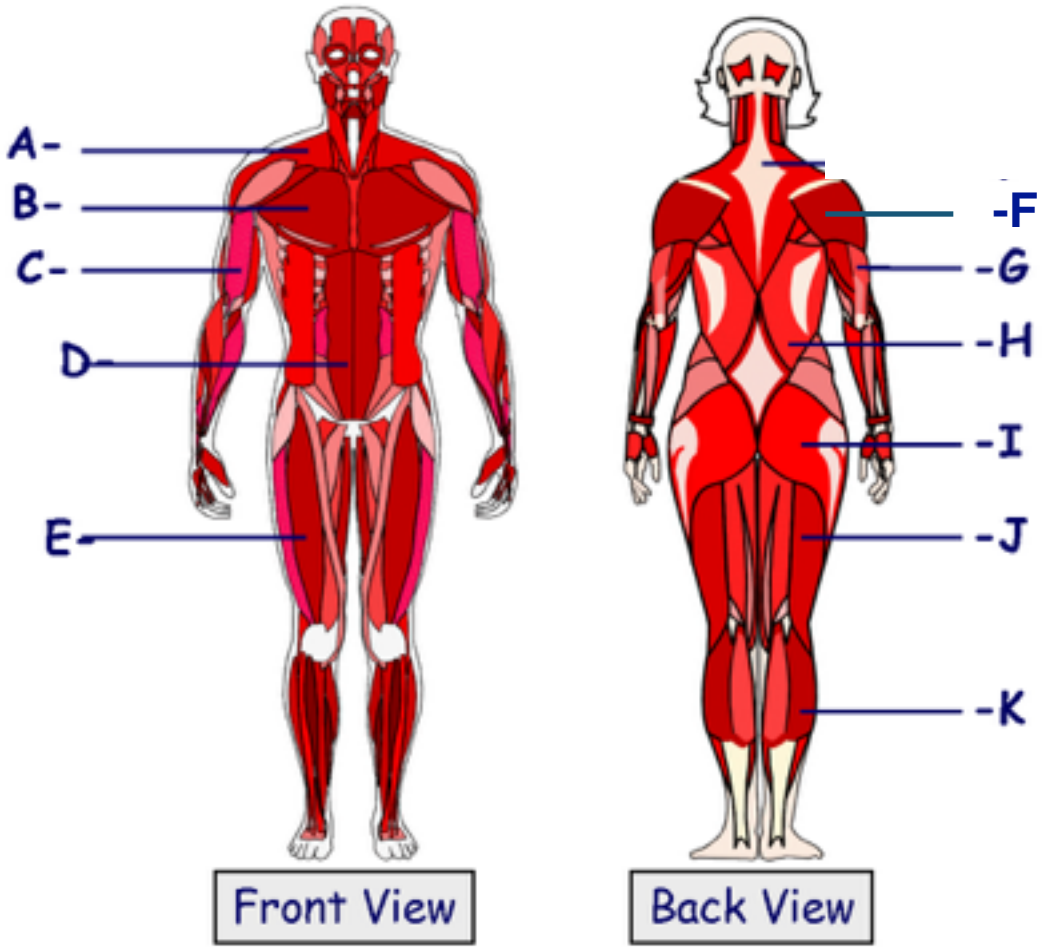

Abdominals _____

Latismus Dorsi _____

Trapezius _____

Hamstring _____

Gastrocnemius _____

Deltoids _____

Tricep _____

Quadricep _____

Bicep _____

Pectorals _____

Gluteus Maximus ____